Framing

Exercise 1:

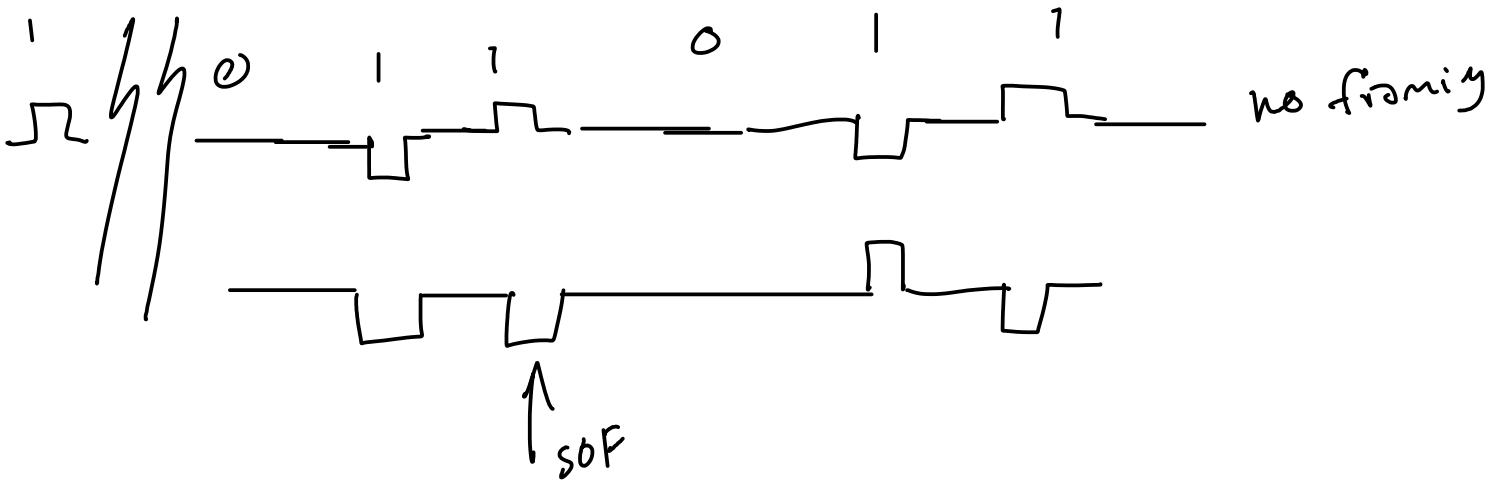

Draw the waveform for an AMI-RZ encoded sequence of bits '011011' assuming the previous mark was transmitted as a positive pulse. Draw the waveform assuming the second '1' indicates the start of a frame.

Exercise 2: Preambles such as this allow multiple transmission formats to be used in a backwards-compatible way. What might be some disadvantages of using such a preamble? *Hint: to be decoded by old ("legacy") devices the preamble must be transmitted at the lowest possible data rate. This can be 100 times slower than the fastest devices.*

slows down

Exercise 3:

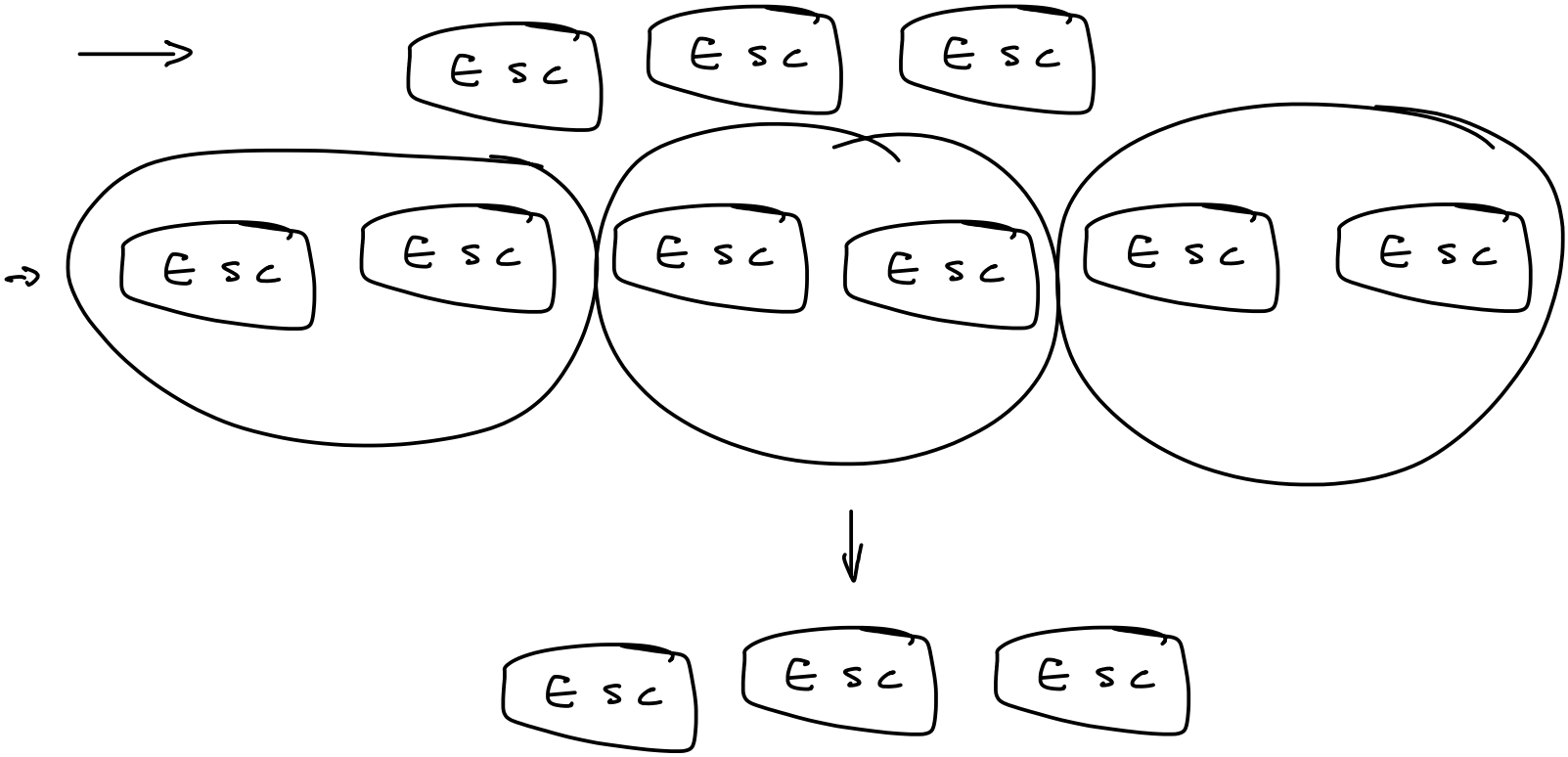

By how much does the use of escape characters slow down a link transmitting a continuous stream of escape characters?

data rate is $\frac{1}{2}$ of WWB

Exercise 4: What sequence of bytes would be sent to transmit a PPP-encapsulated frame containing the bytes 0xff 0x03 0x7d 0x1b 0x7e?

① 7e → flag

② 7d → escape

7e ff 03 7d 7d 1b 7d 7e fe

flag S.O.F.

esc.

esc.

flag E.O.F.

ff 03 7d 1b 7e

7e - - - - - 7d 7d - - - - - 7e

7d 7d 7d 7d

7d 7d

Exercise 5: You receive the sequence of bits 10001101 and are told that bit stuffing was used to limit runs of 0 to three or fewer. What was the original data sequence? _____

stuffed bit

1	0	0	0	1	1	0	1
0	1	2	3	0	0	1	0

1 0 0 0 1 0 1 ← original data

Exercise 6: Write out the complete sequence of 1's and 0's required to transmit the 12 bits 0110 1111 1100. Include the start and end flag sequences and any necessary bit stuffing.

flag $\boxed{0111\ 1110}$

stuffed bit

data 0 1 1 0 1 111 1 0 1 0 0

0 1 2 0 1 2 3 4 5 0 1 0 0

flag $\boxed{0111\ 1110}$

Exercise 7: An HDLC receiver sees the sequence 1000 0111 1110 1111 1001 0111 1110 0110. What data bits were contained within the frame?

previous

next frame

1 1 1 1 1 ~~0~~ 0 1

1 2 3 4 5 0 1

1 1 1 1 1 0 1 ← data in frame

Exercise 8:

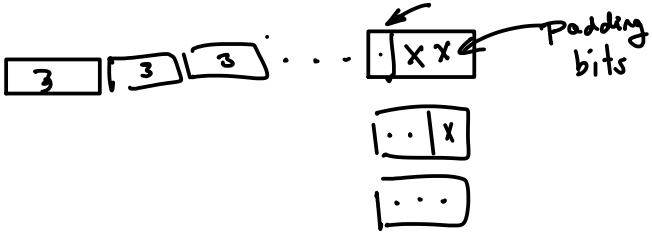

A physical layer transmits 3 bits per symbol. A frame of 128 bytes is being transmitted. How many padding bits will have to be added to the frame?

8 = #bits/byte.

128 bytes. $2^7 \cdot 2^3 = 2^{10} = 1024$ 3 bits/symbol

$\frac{1024}{3}$ = # symbols

$= 341\ \frac{1}{3}$

need 2 padding bits

$n = \frac{\#\text{ bits}}{\#\text{ bits/symbol}}$

$\lceil\ \rceil$ $\lfloor\ \rfloor$